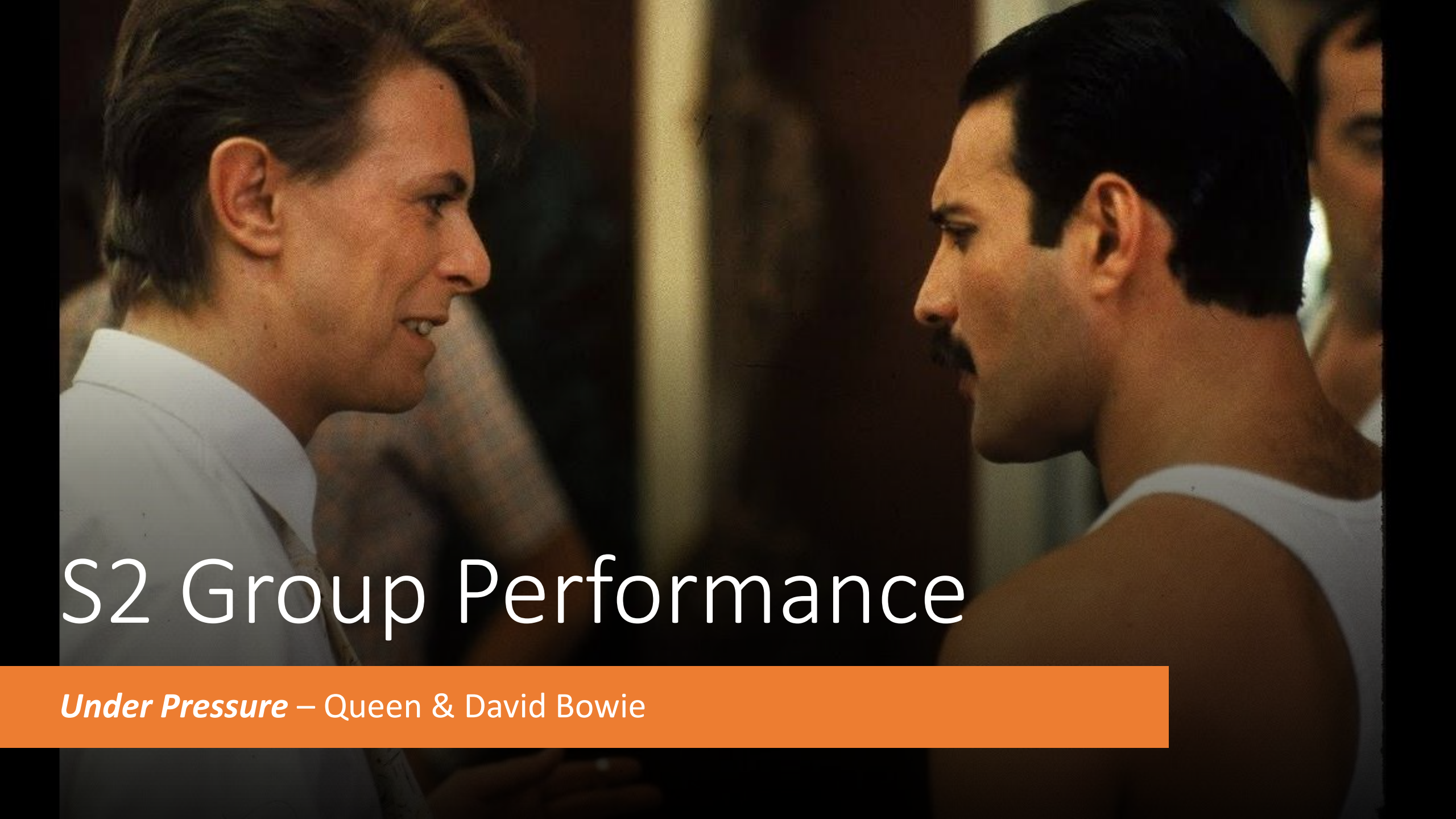

S2 Group Performance

Under Pressure – Queen & David Bowie

Starter Task:

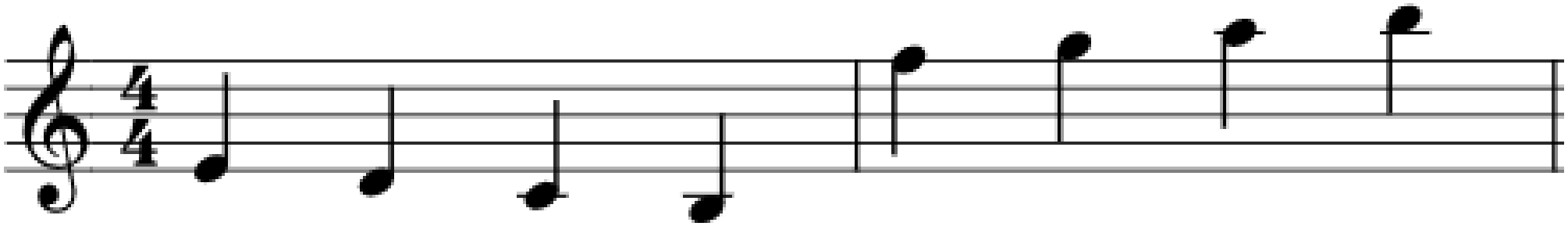

*Can you identify the note names **above** and **below** the stave?*

Remember:
In music, the pattern of notes repeat from A – G.

TODAY'S LESSON

Learning Intention

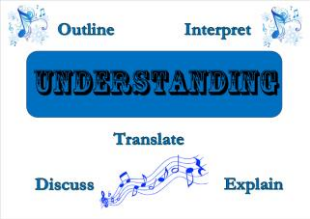

- Today we will ***develop*** our understanding key signatures.
- To ***develop*** our confidence when identifying note names and rests.

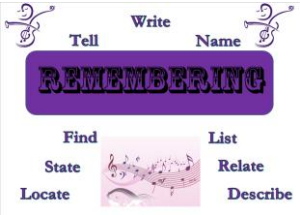

- To ***develop*** an understanding of a tie.

Success Criteria

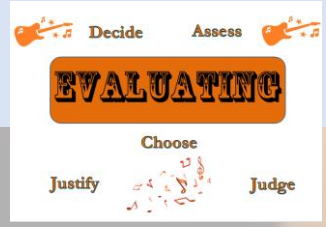

- I have developed my understanding of key signatures and the key signature for this piece of music.

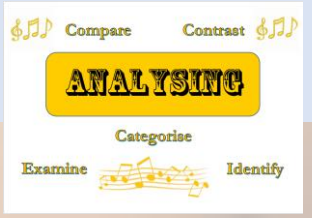

- I have confidently identified note names, rests and understood the definition of a tie.

Key Signature

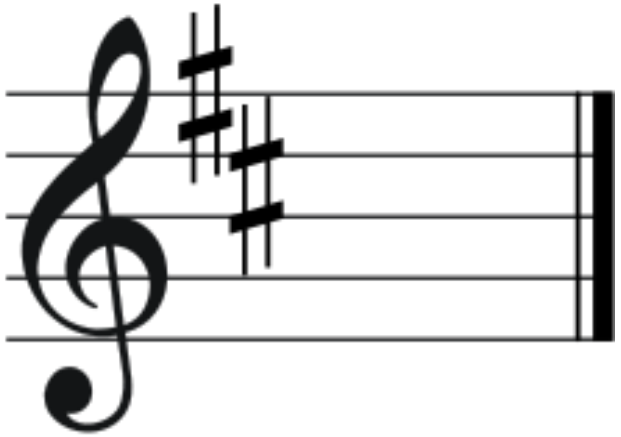

A Key signature is identified at the beginning of a piece of music. This piece is in D major because it has **TWO** sharps in the key signature.

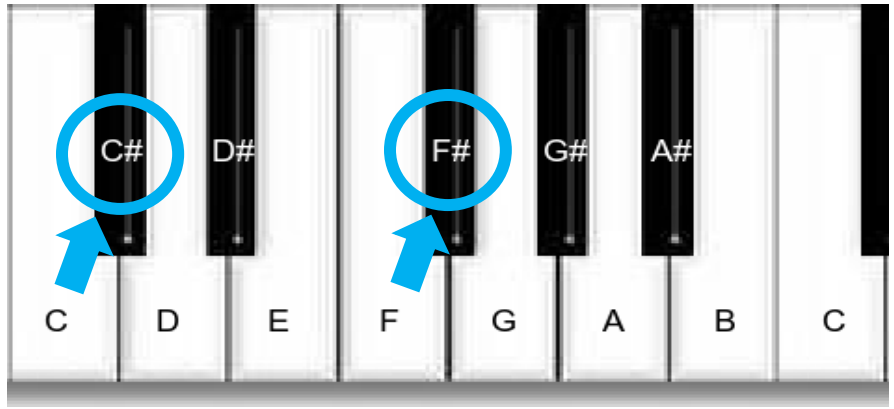

A sharp note moves up by a *semitone*.

Music Literacy Task 1:

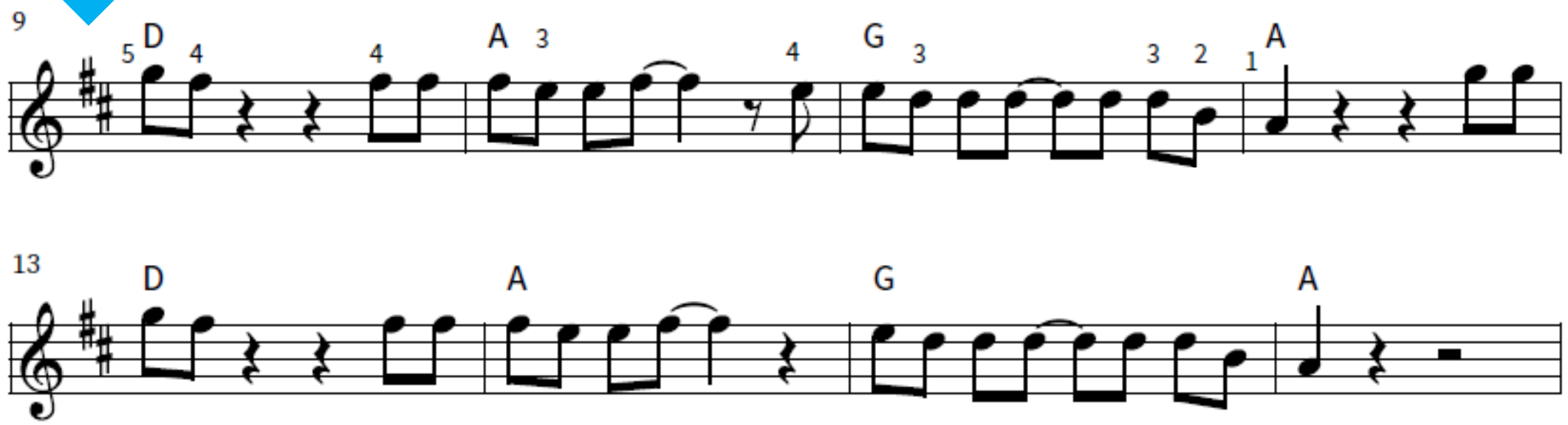

Remember the KEY SIGNATURE.

Identify the note names below.

Music Literacy Task 2:

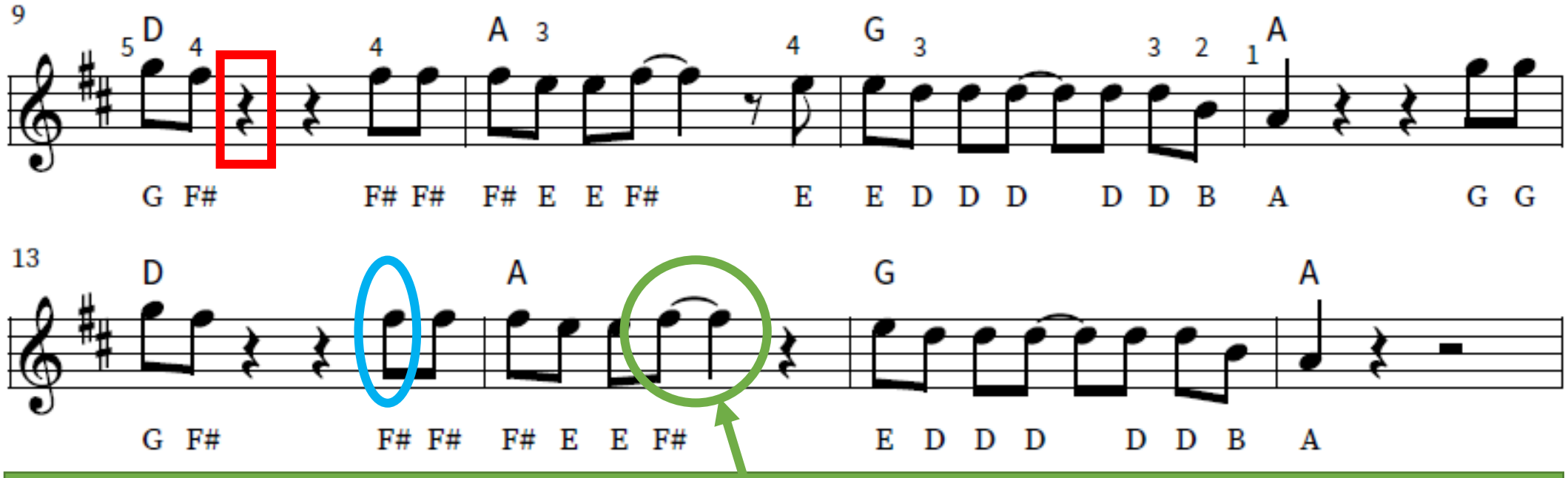

Look at the music and answer the questions below.

1. What is the name of the rest type in the **red** box and how many beats is it worth?
2. How many beats is the note type in the **blue** circle worth?

NEW CONCEPT: A Tie is a line drawn between two notes that have the same name. The value of both notes are added together.

Have we been successful today?

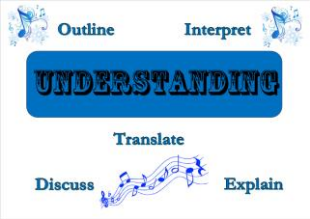

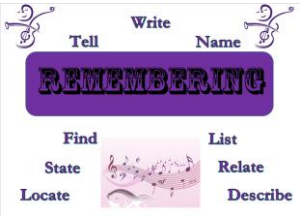

RECAP:

Success Criteria

- I have developed my understanding of key signatures and the key signature for this piece of music.
- I have confidently identified note names, rests and understood the definition of a tie.

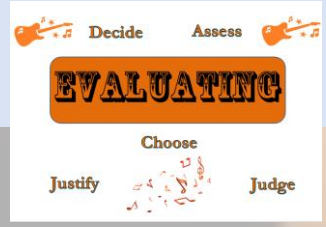

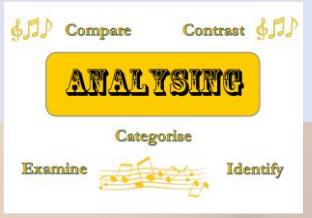